Bottles and Graphs

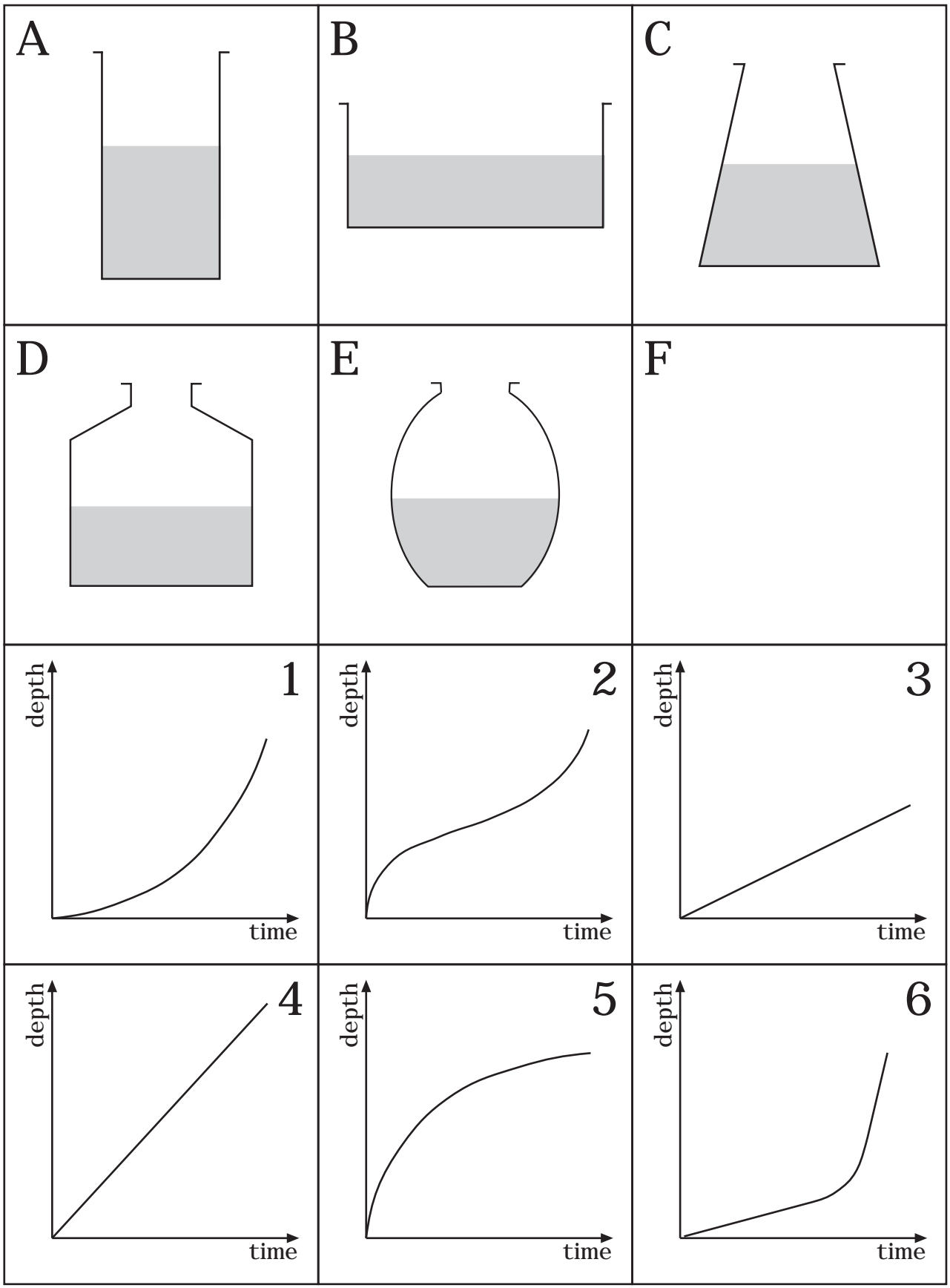

Match each bottle below to the correct graph of depth plotted against time when the bottle is filled with water at a constant rate.
Sketch bottle F which matches the remaining graph.